BS110 Lab section ____ Last Name _____ First Name _____

Mitosis and Meiosis

In this exercise you will be using the following parental cell information to complete a series of drawings. In the space provided below each subheading draw and label each cell's chromosomes. Make sure to label each gene.

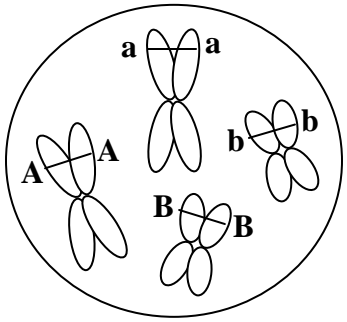

Female

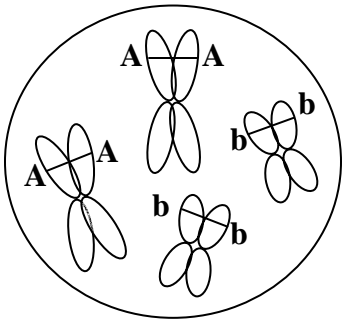

Male

1) Draw the cells in Metaphase of Mitosis

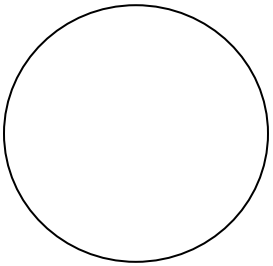

Female

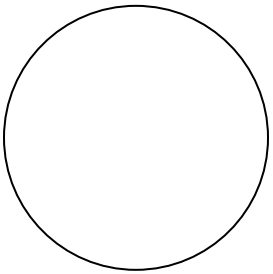

Male

2) Draw the cells in Telophase of Mitosis

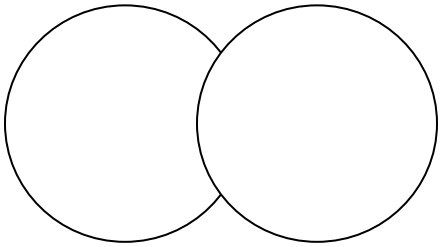

Female

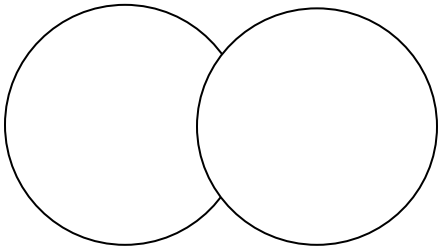

Male

3) Draw the cells in Metaphase I of Mitosis

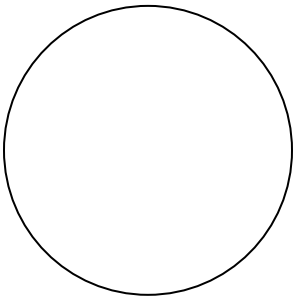

Female

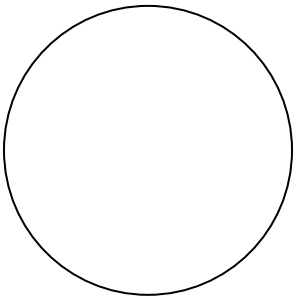

Male

BS110 Lab section ____ Last Name _____ First Name _____

4)

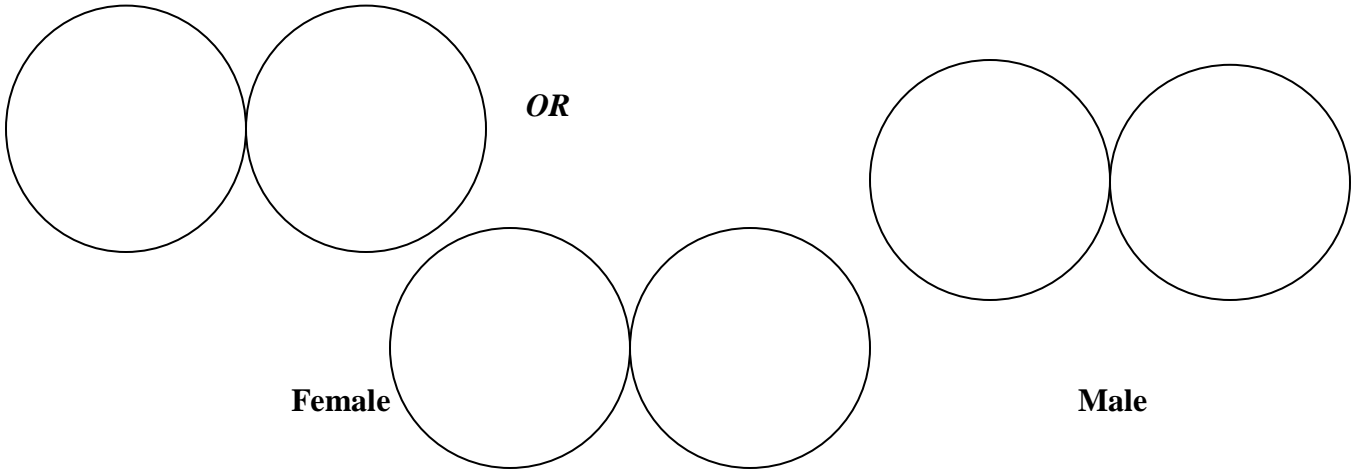

Draw the cells in Metaphase II of Meiosis

5)

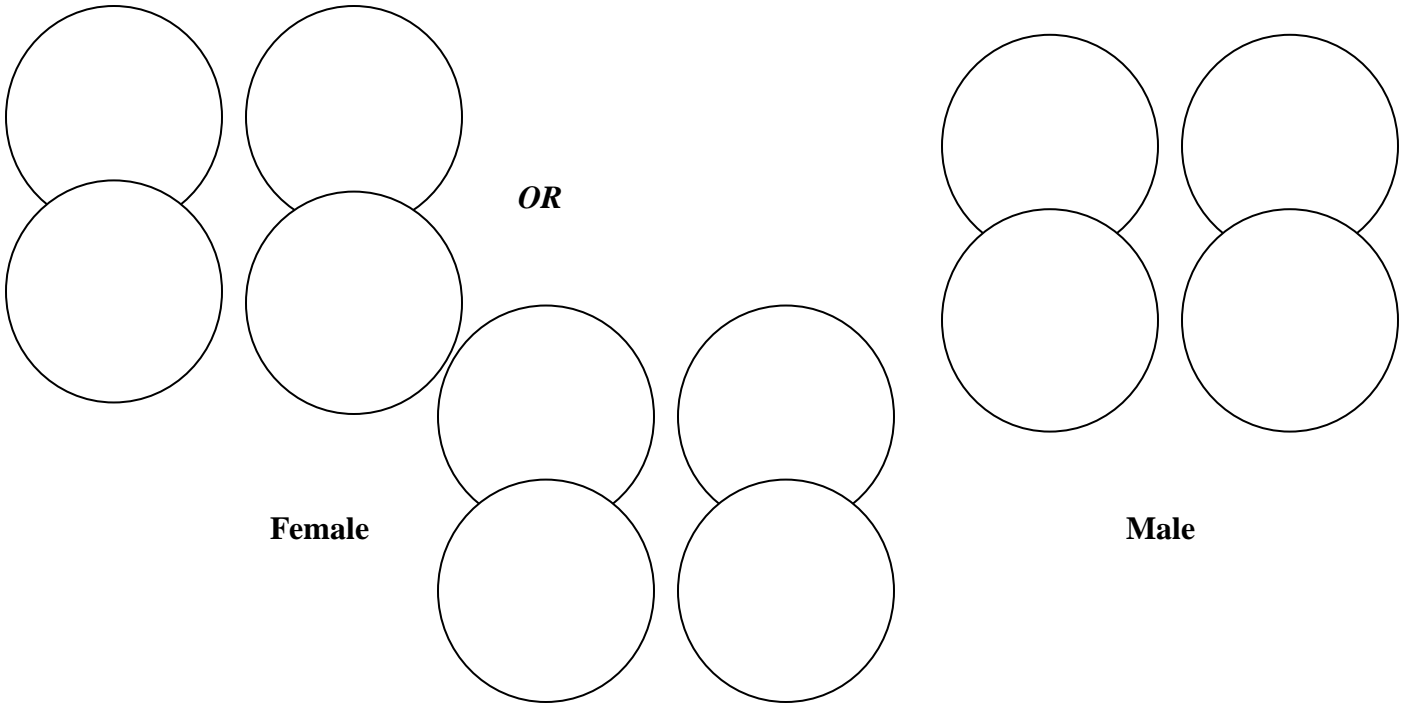

Draw the cells in Telophase II of Meiosis

6) What are the possible genotypes of offspring if this female and male were to mate? *Tip: Use each gamete's genotype to complete the Punnett square*.

		♀			
♂					